TECHNICKÁ UNIVERZITA V LIBERCI

Nové možnosti rozvoje vzdělávání na Technické univerzitě v Liberci

Specifický cíl A3: Tvorba nových profesně zaměřených studijních programů

NPO_TUL_MSMT-16598/2022

Aktivity – prostorové vztahy

Mgr. Petra Pirklová, Ph.D.

Financováno Evropskou unií NextGenerationEU

Národní plán obnovy

MINISTERSTVO ŠKOLSTVÍ, MLÁDEŽE A TĚLOVÝCHOVY

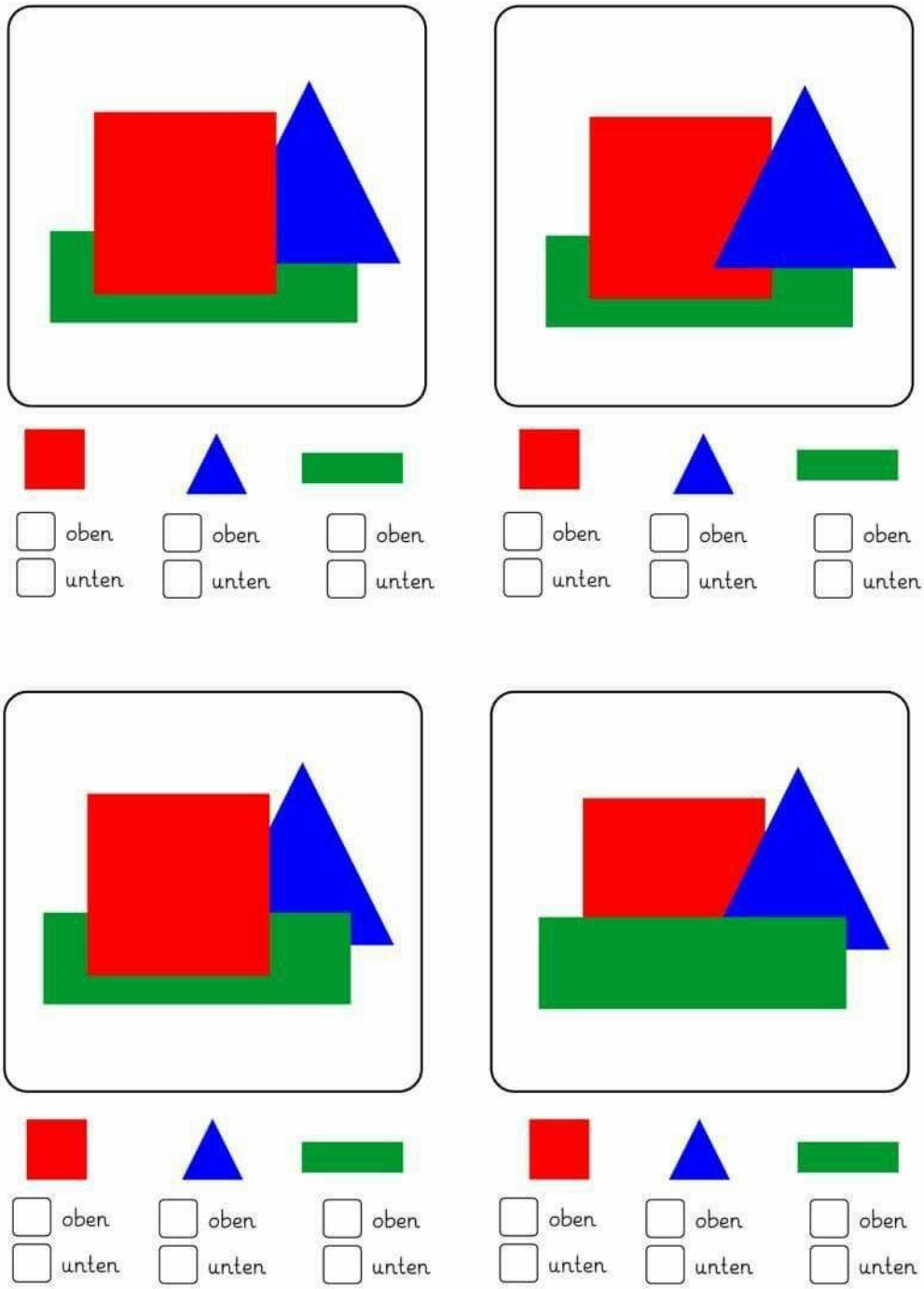

Aktivity – prostorové vztahy

Financováno Evropskou unií NextGenerationEU
Národní plán obnovy
MINISTERSTVO ŠKOLSTVÍ, MLÁDEŽE A TĚLOVÝCHOVY

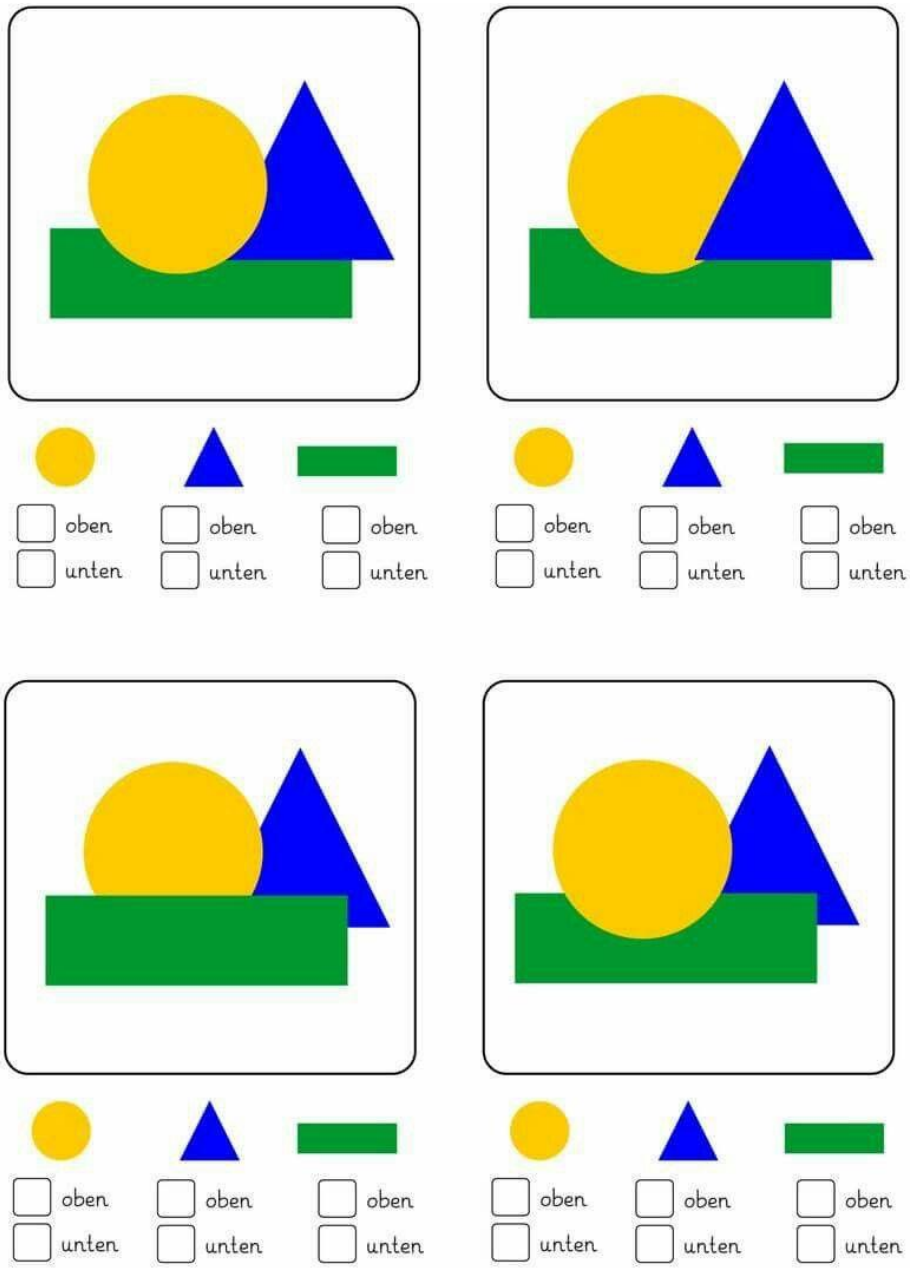

Financováno Evropskou unií NextGenerationEU
Národní plán obnovy
MINISTERSTVO ŠKOLSTVÍ, MLÁDEŽE A TĚLOVÝCHOVY

Würfelgebäude und ihre Baupläne

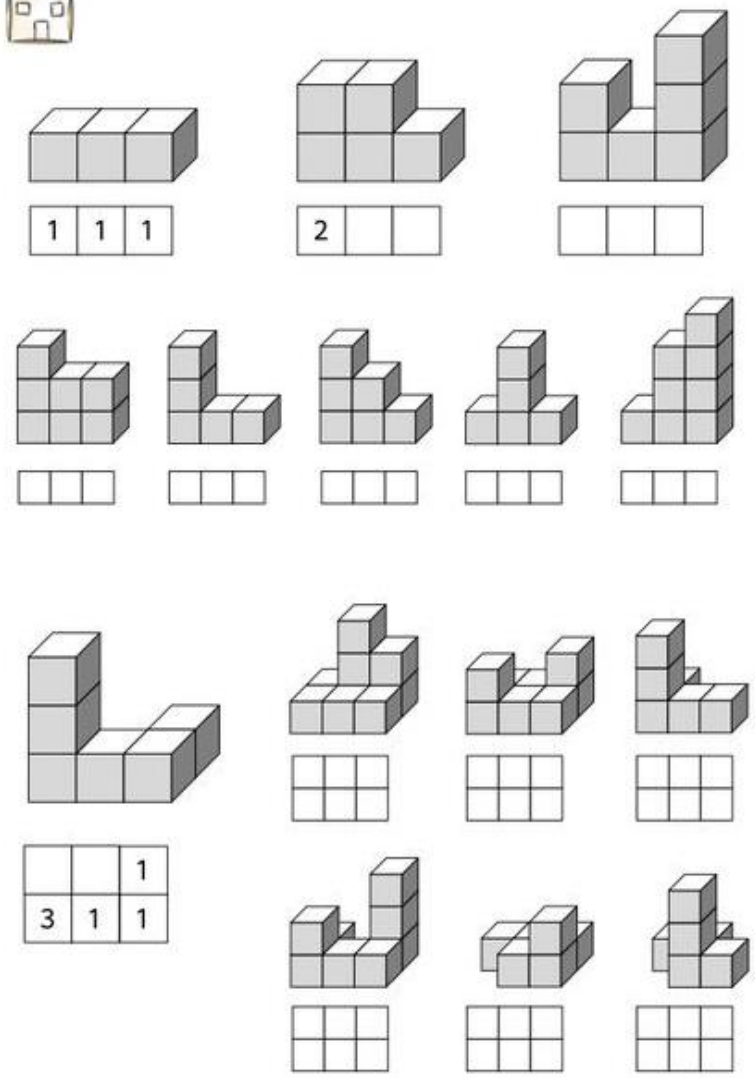

Financováno Evropskou unií NextGenerationEU
Národní plán obnovy
MINISTERSTVO ŠKOLSTVÍ, MLÁDEŽE A TĚLOVÝCHOVY

Které dva tvary složí tvar prostřední?

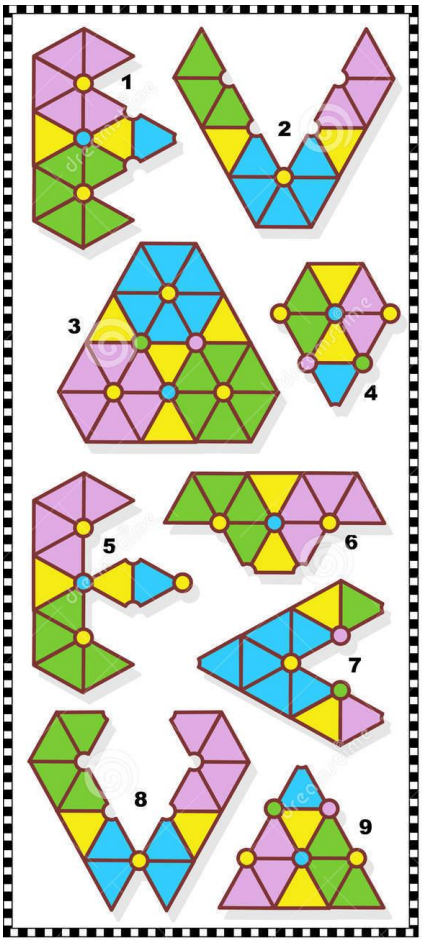

ANSWER: 2, 9.

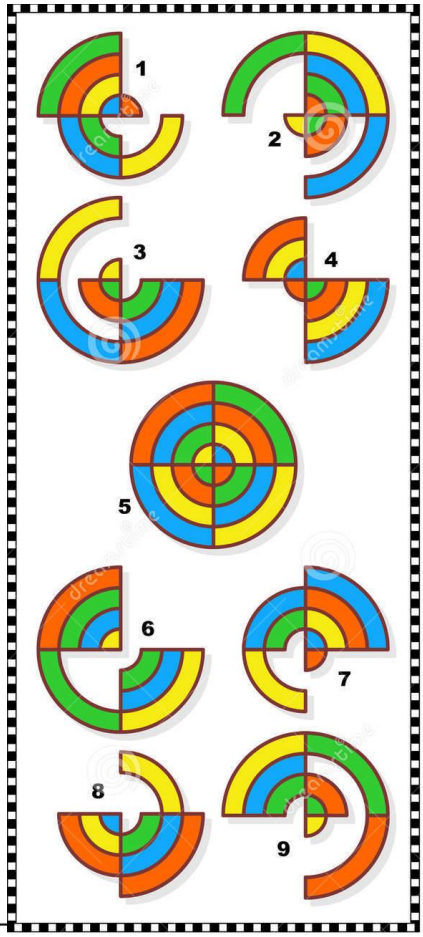

ANSWER: 2, 8.

Financováno Evropskou unií NextGenerationEU
Národní plán obnovy
MINISTERSTVO ŠKOLSTVÍ, MLÁDEŽE A TĚLOVÝCHOVY

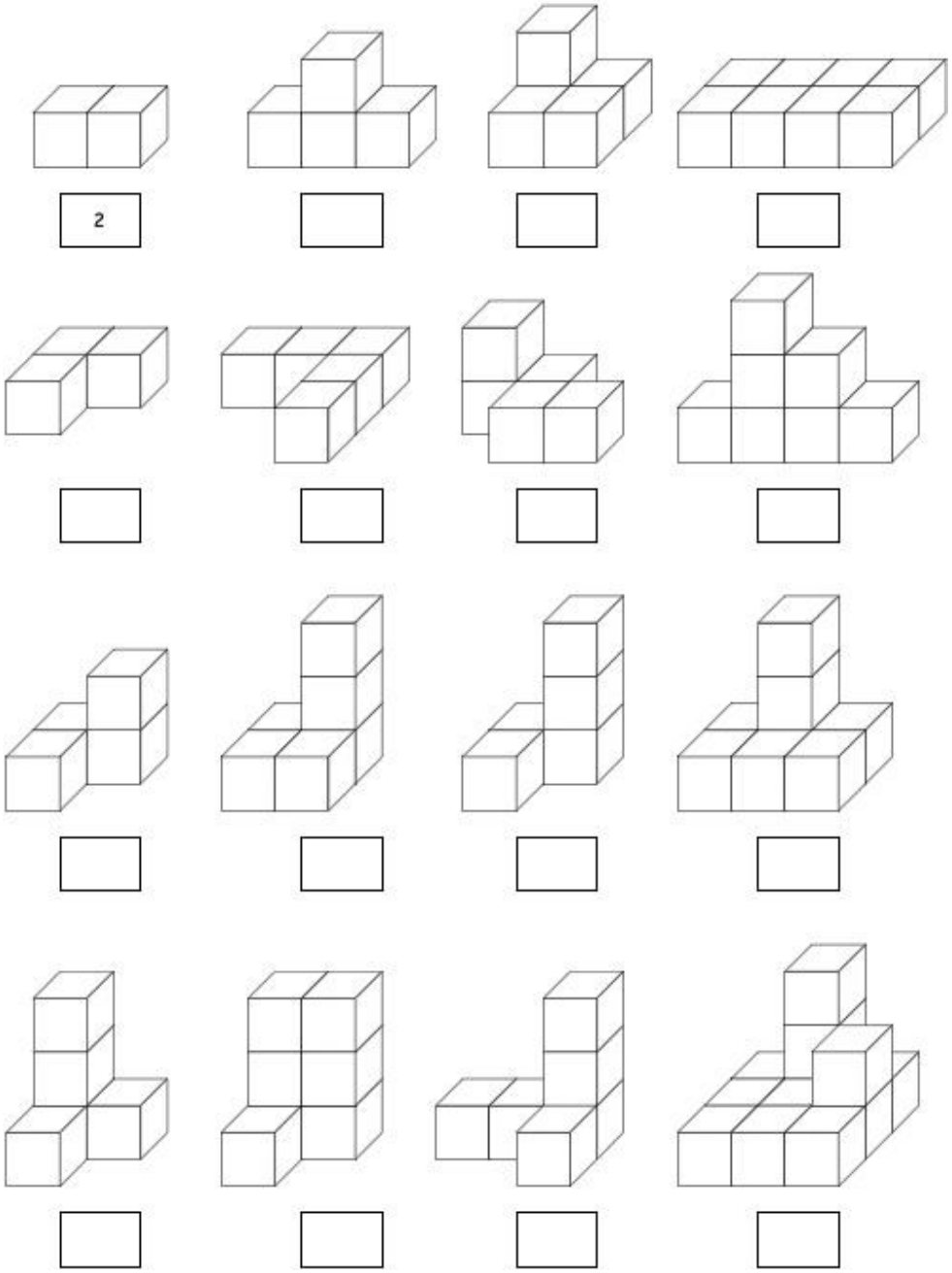

Financováno Evropskou unií NextGenerationEU
Národní plán obnovy
MINISTERSTVO ŠKOLSTVÍ, MLÁDEŽE A TĚLOVÝCHOVY

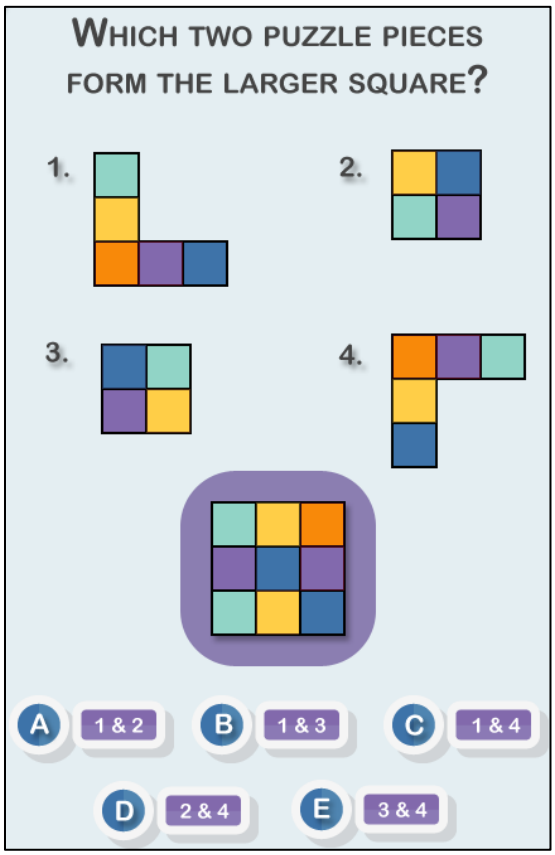

Financováno Evropskou unií NextGenerationEU
Národní plán obnovy
MINISTERSTVO ŠKOLSTVÍ, MLÁDEŽE A TĚLOVÝCHOVY

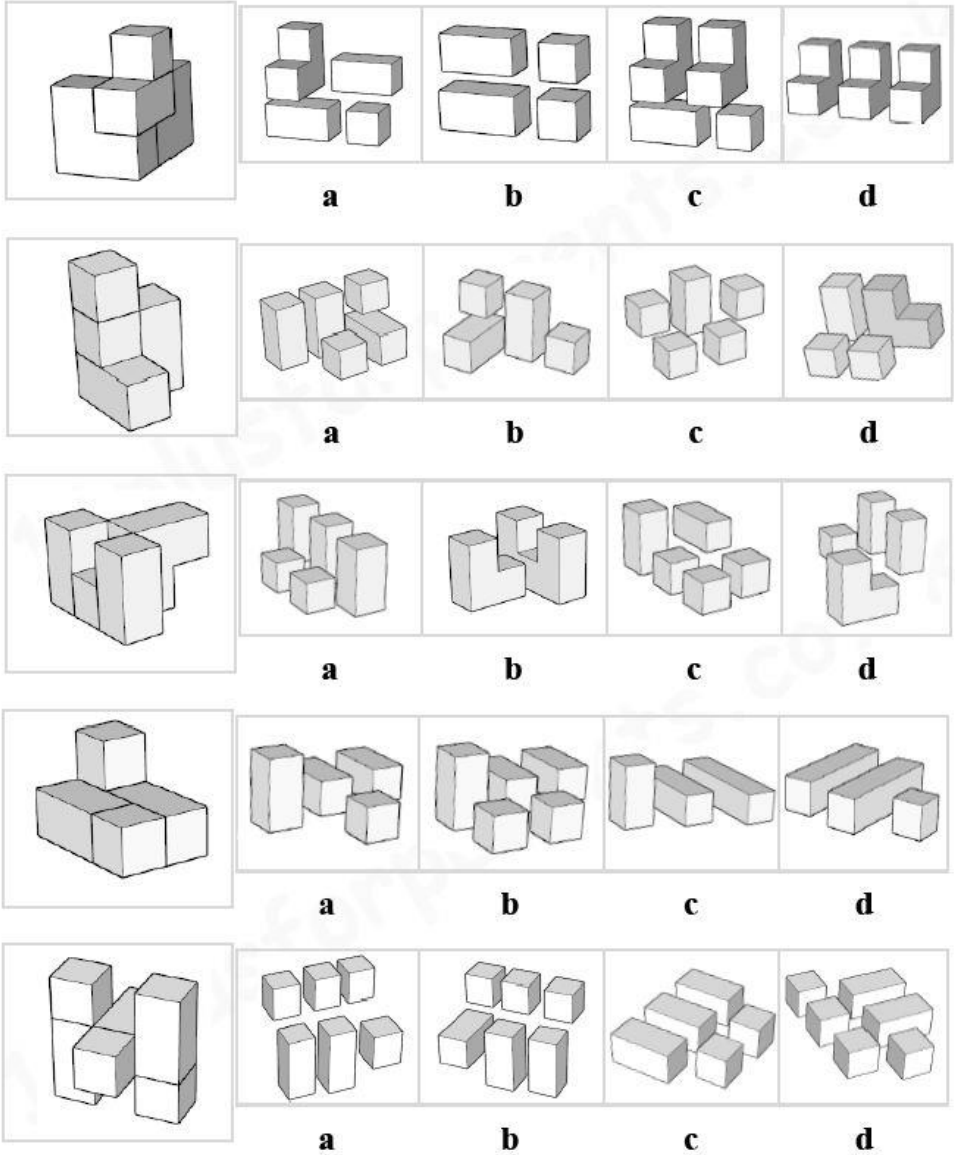

Spatial Reasoning - Building Blocks

Financováno Evropskou unií NextGenerationEU
Národní plán obnovy
MINISTERSTVO ŠKOLSTVÍ, MLÁDEŽE A TĚLOVÝCHOVY

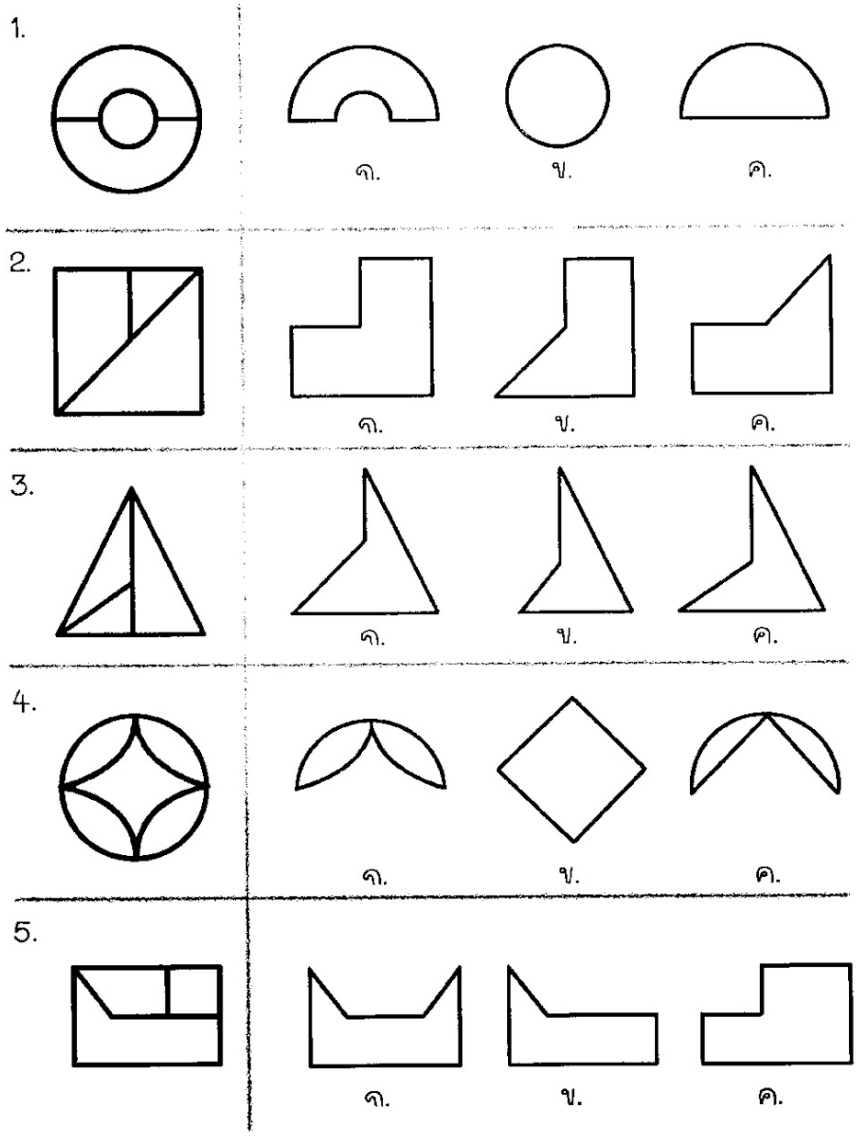

Jaký tvar se vyskytuje v obrazci vlevo?

Financováno Evropskou unií NextGenerationEU
Národní plán obnovy
MINISTERSTVO ŠKOLSTVÍ, MLÁDEŽE A TĚLOVÝCHOVY

1.

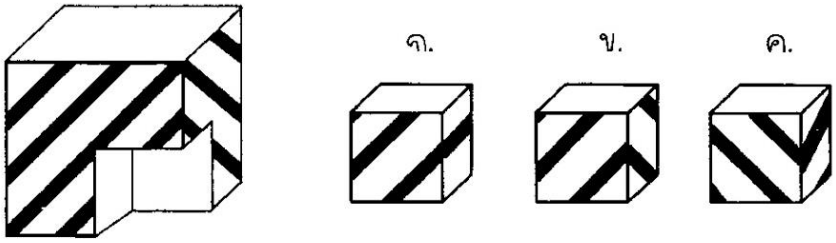

2.

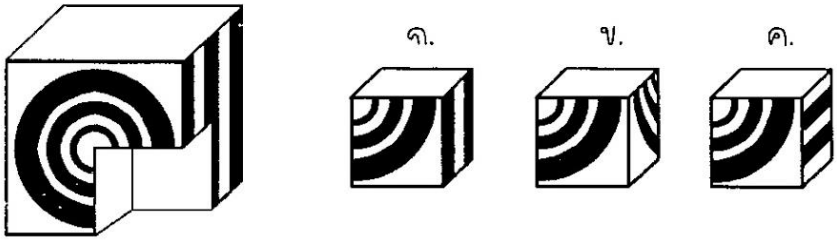

3.

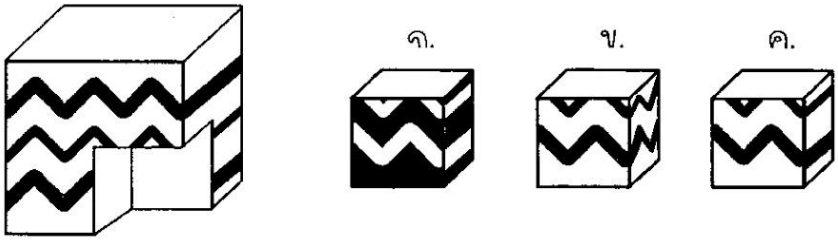

4.

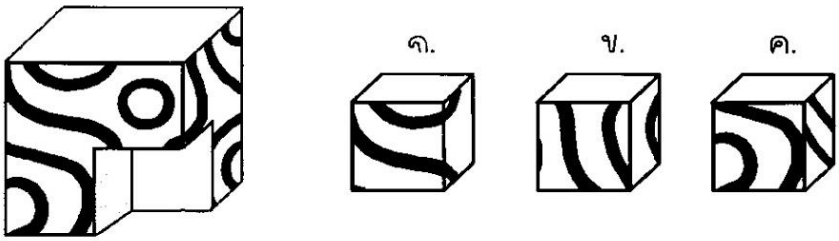

Financováno Evropskou unií NextGenerationEU
Národní plán obnovy
MINISTERSTVO ŠKOLSTVÍ, MLÁDEŽE A TĚLOVÝCHOVY

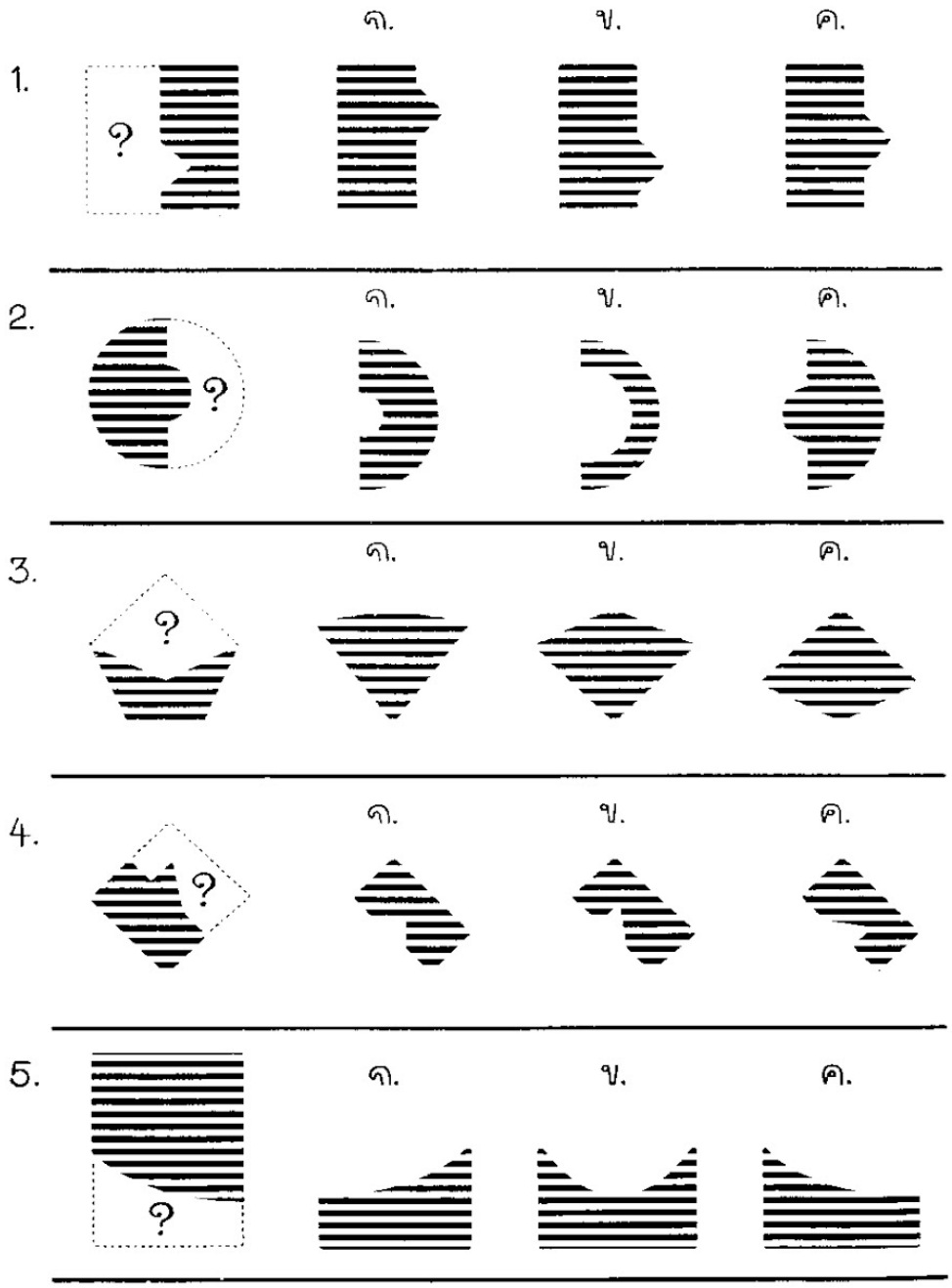

Financováno Evropskou unií NextGenerationEU
Národní plán obnovy
MINISTERSTVO ŠKOLSTVÍ, MLÁDEŽE A TĚLOVÝCHOVY

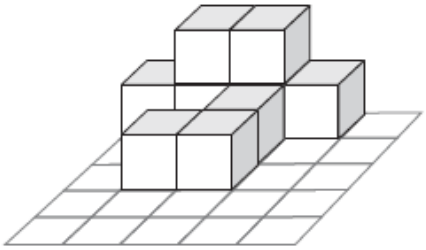

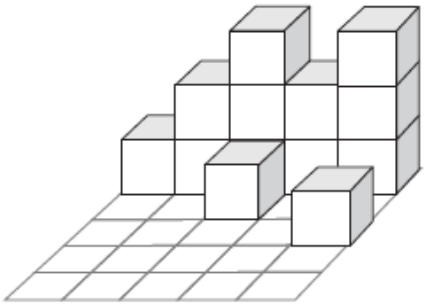

1	2	2	—	
		—		
	—	—		

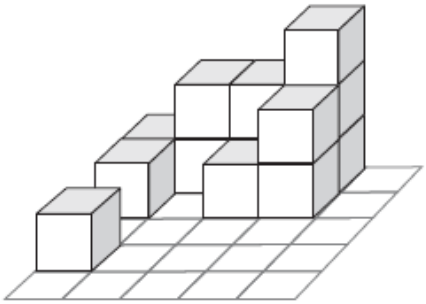

—	—	—	—	—
		—		
				—

Financováno Evropskou unií NextGenerationEU

Národní plán obnovy

MINISTERSTVO ŠKOLSTVÍ, MLÁDEŽE A TĚLOVÝCHOVY

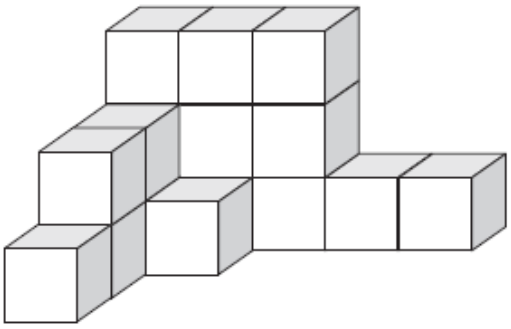

_____ cubes

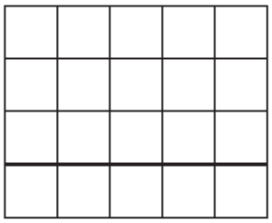

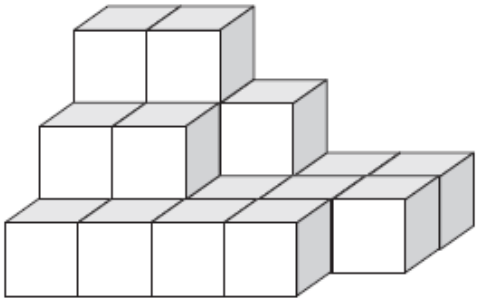

_____ cubes

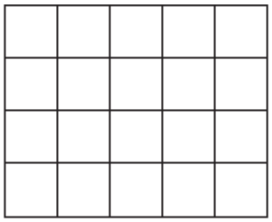

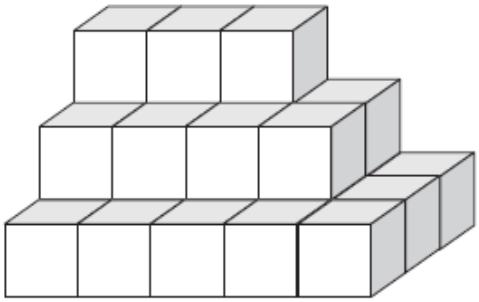

_____ cubes

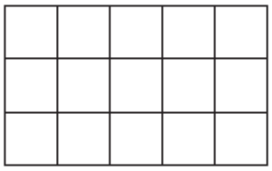

Financováno Evropskou unií NextGenerationEU

Národní plán obnovy

MINISTERSTVO ŠKOLSTVÍ, MLÁDEŽE A TĚLOVÝCHOVY

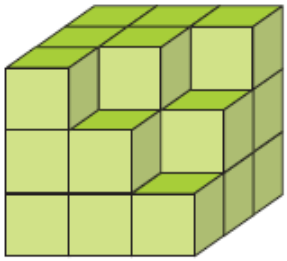

missing cubes: _____

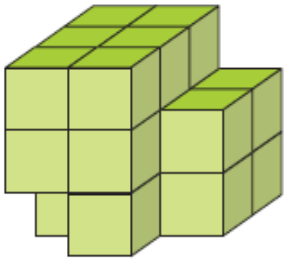

missing cubes: _____

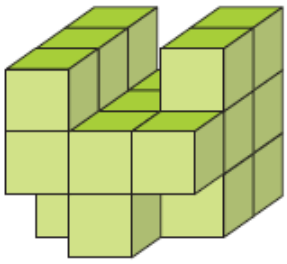

missing cubes: _____

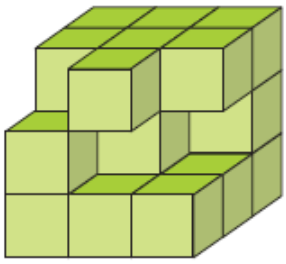

missing cubes: _____

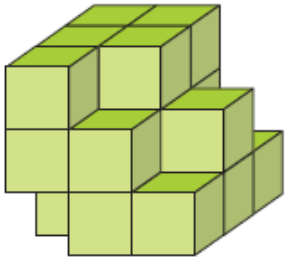

missing cubes: _____

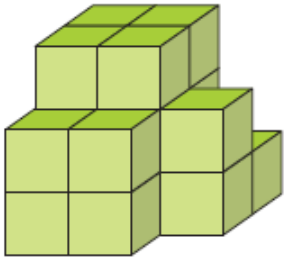

missing cubes: _____

Financováno Evropskou unií NextGenerationEU

Národní plán obnovy

MINISTERSTVO ŠKOLSTVÍ, MLÁDEŽE A TĚLOVÝCHOVY